Decimal Equivalents for Halves and Quarters

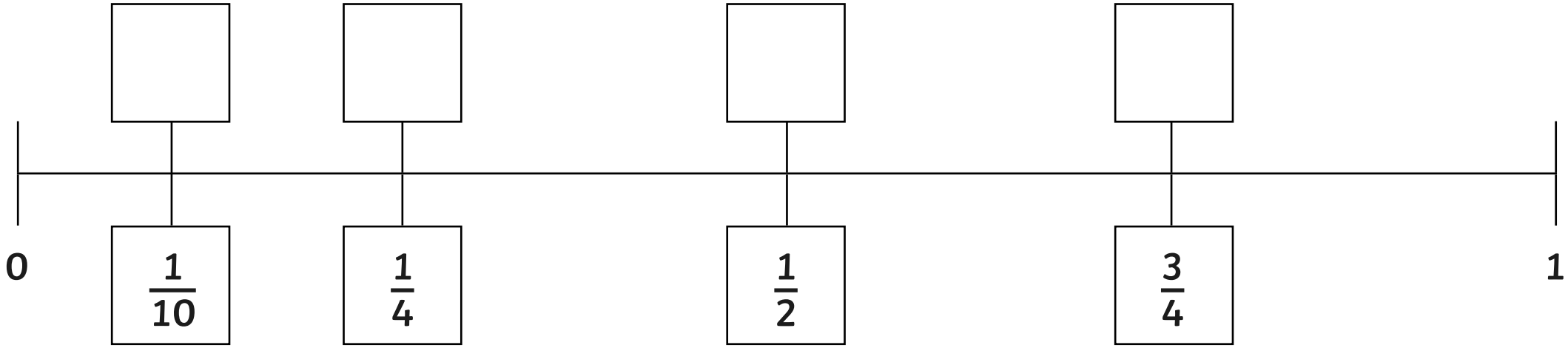

Cut out the decimal number cards and stick them in the correct places on the number line.
Can you add any other fractions or decimal numbers to your number line?

0.5	0.25	0.1	0.75

Decimal Equivalents for Halves and Quarters

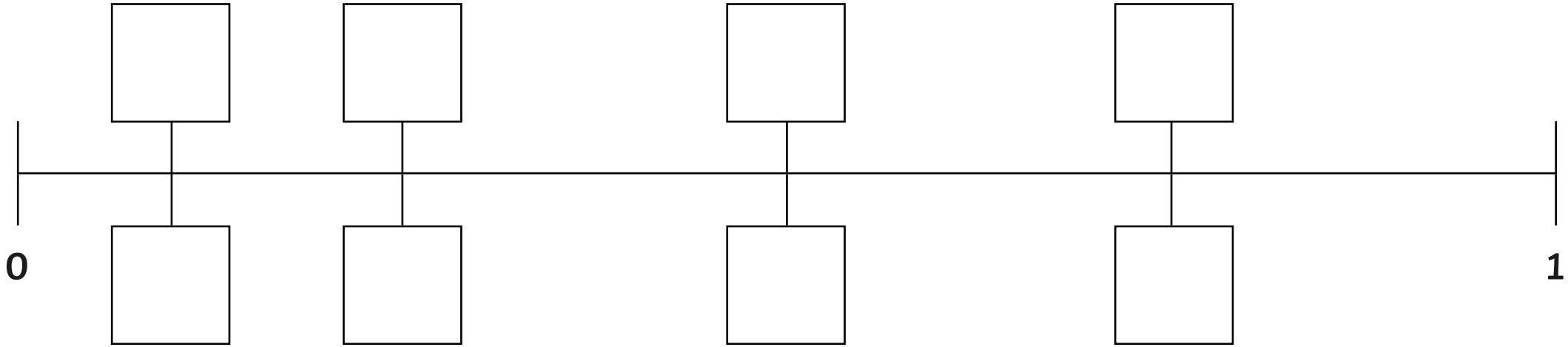

Cut out the fraction and decimal number cards and stick them in the correct places on the number line.
Can you add any other fractions or decimal numbers to your number line?

0.5	$\frac{3}{4}$	$\frac{1}{10}$	0.75	$\frac{1}{4}$	0.25	0.1	$\frac{1}{2}$

Decimal Equivalents for Halves and Quarters

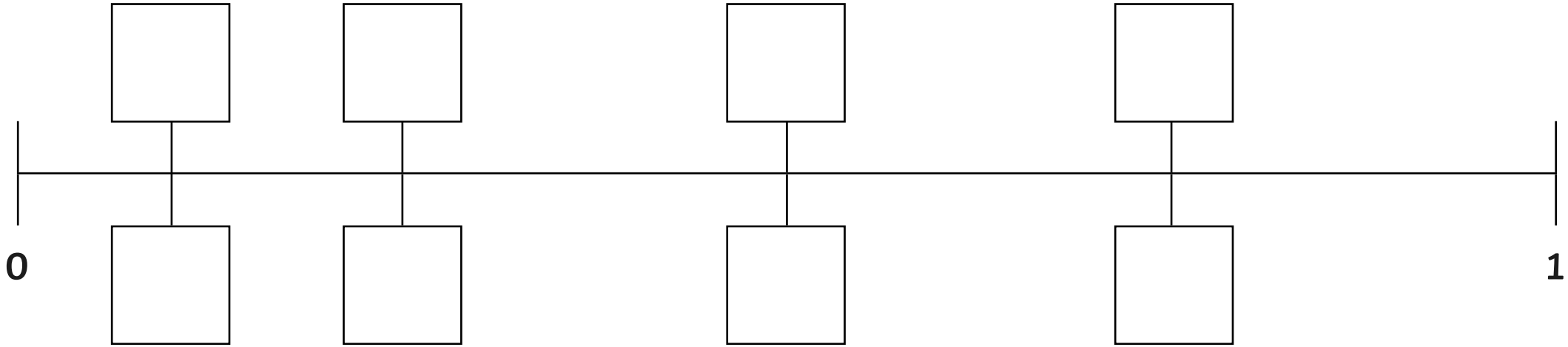

Cut out the fraction number cards and stick them in the correct places on the number line.
Write the equivalent decimal numbers in the correct boxes on the number line.
Can you add any other fractions or decimal numbers to your number line?

$\frac{3}{4}$	$\frac{1}{10}$	$\frac{1}{4}$	$\frac{1}{2}$

Decimal Equivalents for Halves and Quarters **Answers**

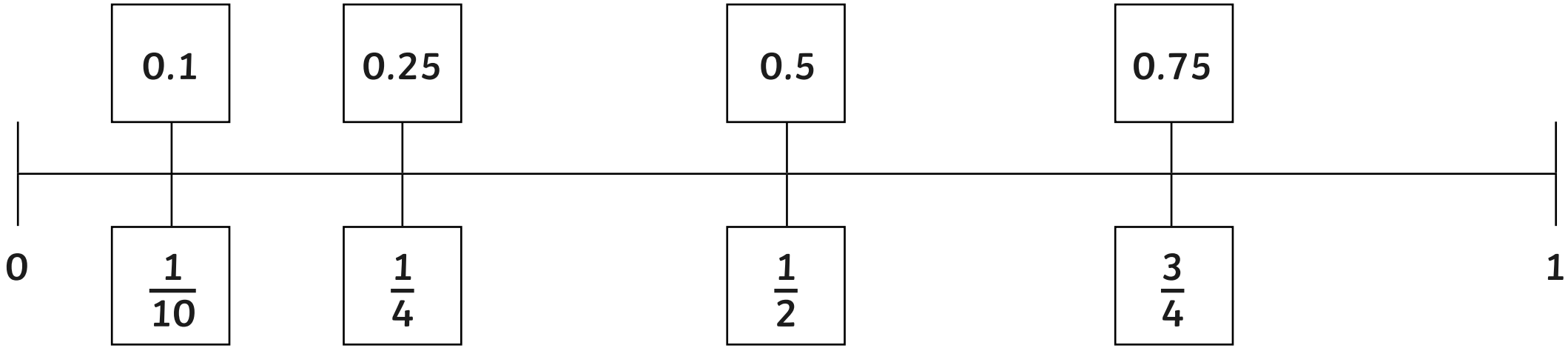

Can you add any other fractions or decimal numbers to your number line?